Leon County Middle Schools – Summer Math Worksheets – 7th Grade Math

This summer math worksheet is for students *entering* the 7th grade math class. Work the following problems over the summer. Be sure to show ALL your work neatly on a separate sheet of paper. Your teacher will ask for this in August for a grade. NO Calculators should be used on this worksheet.

Evaluate each expression:

1. 1.3 + 0.6
2. 3.7 + 4.4
3. 6.9 – 2.9 + 1.74
4. 6.42 + 5.7 – 7.84
5. 6.7 x 5.4
6. 6.8 x 3.9
7. 9.3 ÷ 1.5
8. 5.7 ÷ 0.3
9. $\frac{1}{6} + 3\frac{4}{5}$
10. $2\frac{3}{4} + 4\frac{3}{8}$
11. $4\frac{2}{3} - \frac{4}{7}$
12. $3\frac{7}{8} - 1\frac{1}{6}$

Write each decimal as a percent:

13. 1.94
14. 0.84
15. 0.05

Solve each equation:

16. r – 7 = 2
17. 3 + p = 11
18. 2x = 6
19. $\frac{x}{4} = 2$
20. w – 8 = 20
21. $\frac{a}{8} = 5$

Write the name of each decimal place indicated with the underline.

22. 4,84<u>3</u>.392
23. 5.536<u>8</u>491
24. 9,374.<u>2</u>853

Evaluate each expression:

25. 2 x 2 x 5

26. 4 – 9 ÷ 3

27. 17 - 3 x 4 + 2

28. 16 ÷ (5 – 3 + 2)

29. (11 - (6 – 3)) ÷ 2

30. 15 + 12 ÷ 3 x 5

Do the prime factorization for the following:

31. 40

32. 64

33. 48

Find the perimeter AND the area of each polygon:

34.

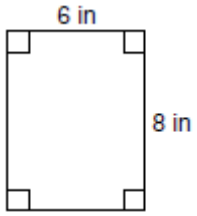

35.

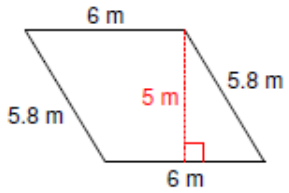

36.

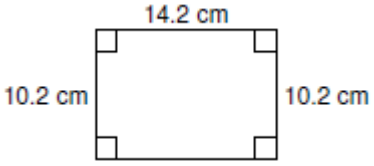

37.

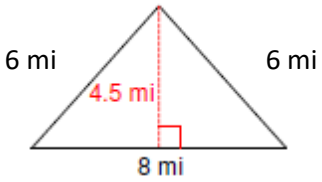

38.

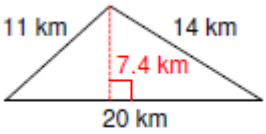

39.

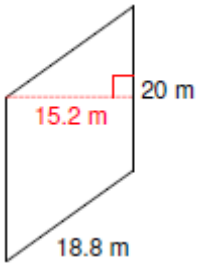

Find the volume of the following polyhedra:

40.

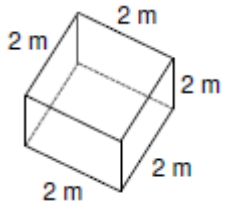

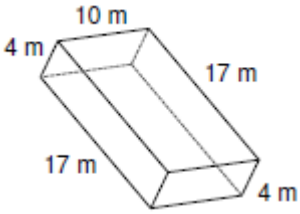

41.

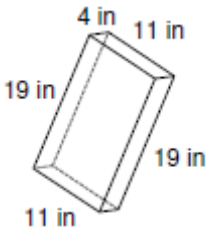

42. A rectangular prism measuring 10 m long, 7 m wide and 12 m tall.